N4 Applications of Maths – Scale Drawings

1. Make a scale drawing for each of the situations below to find the height of each object.

a.

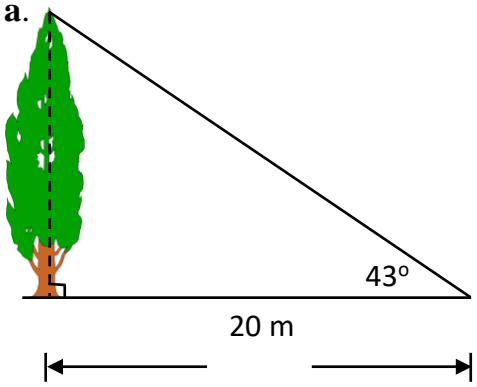

Scale : 1 cm to 2 m

b.

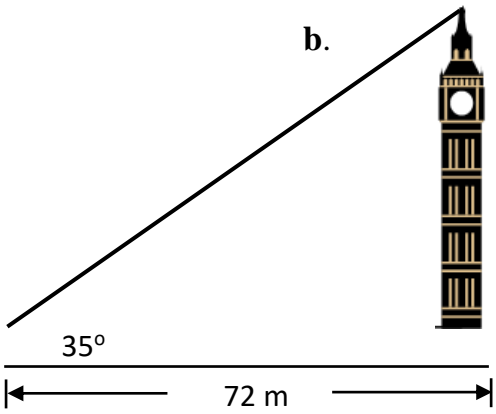

Scale : 1 cm to 10 m

c.

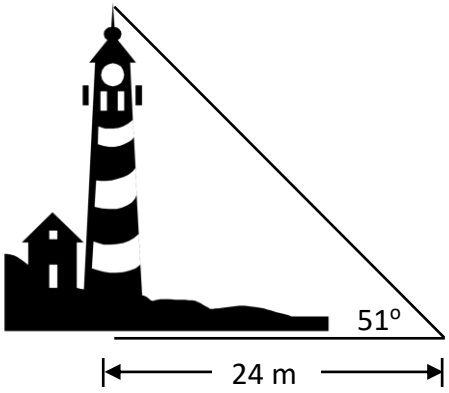

Scale : 1 cm to 3 m

d.

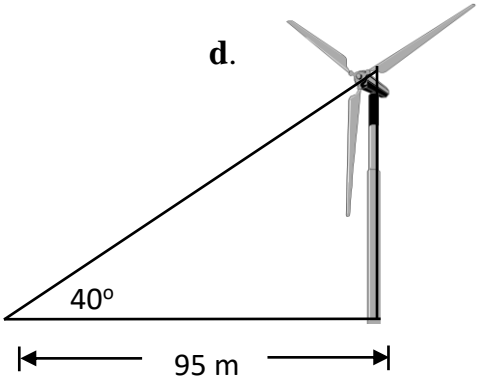

Scale : 1 cm to 10 m

2.

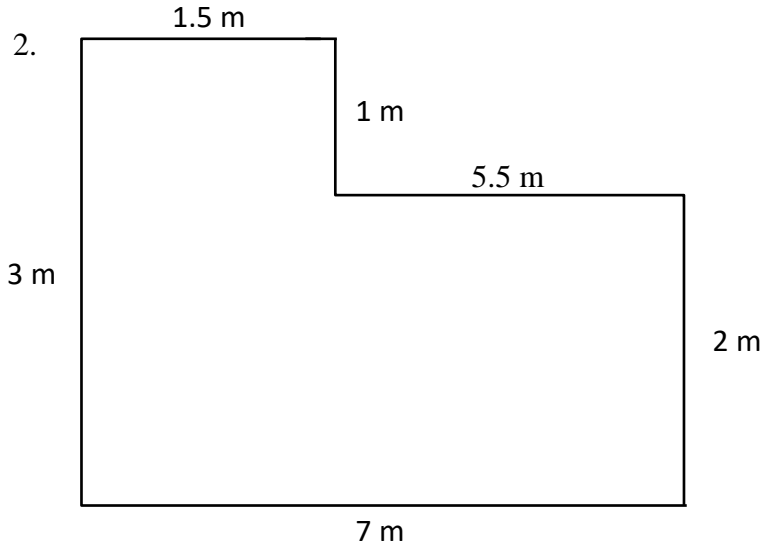

Adam is planning to build an extension onto his house. He draws out a sketch.

All the angles are right angles.

Make a scale drawing of the plan using a scale of 1cm to 0.5 m.